Observe os conjuntos e complete o quadro:

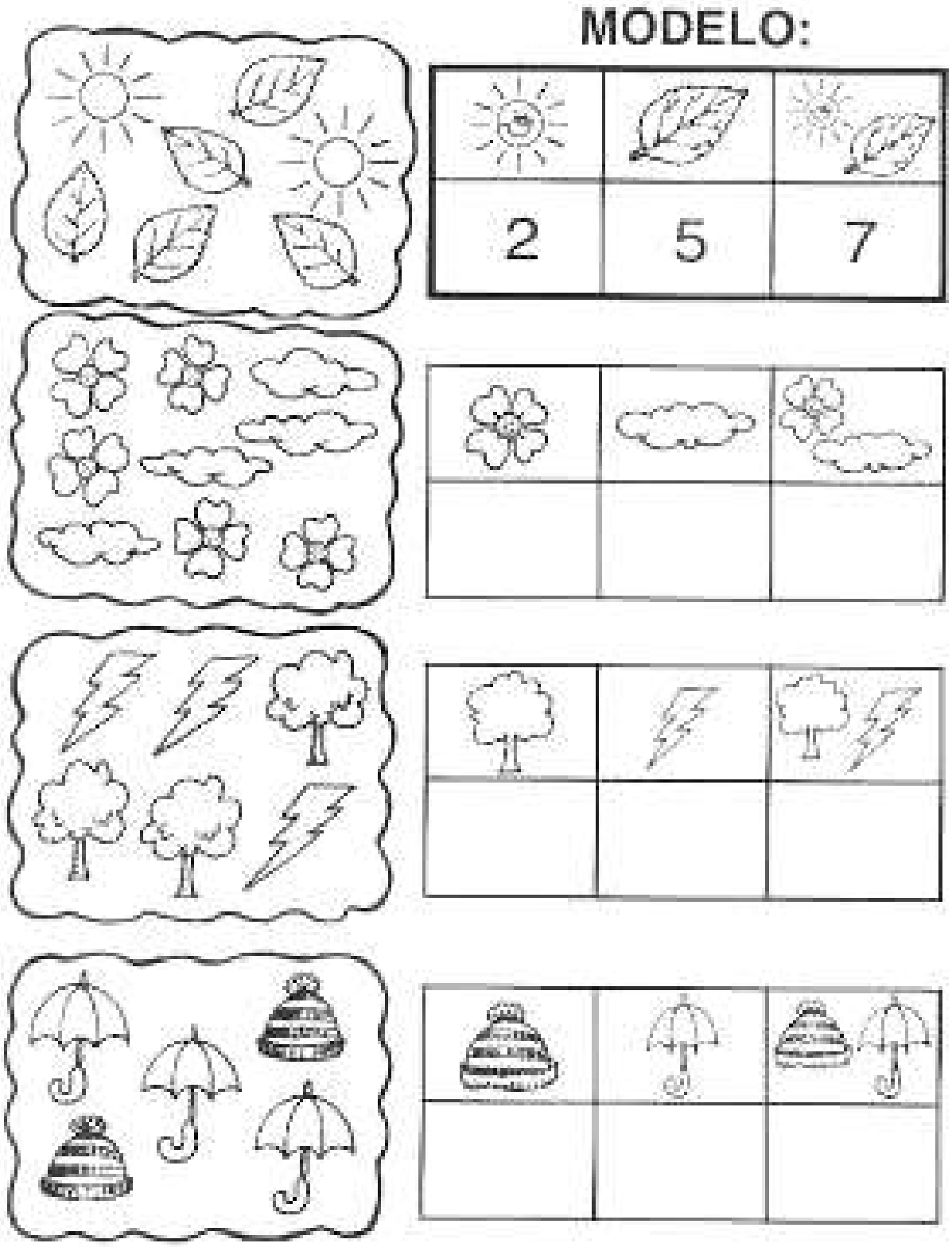

Aluno(a): _____